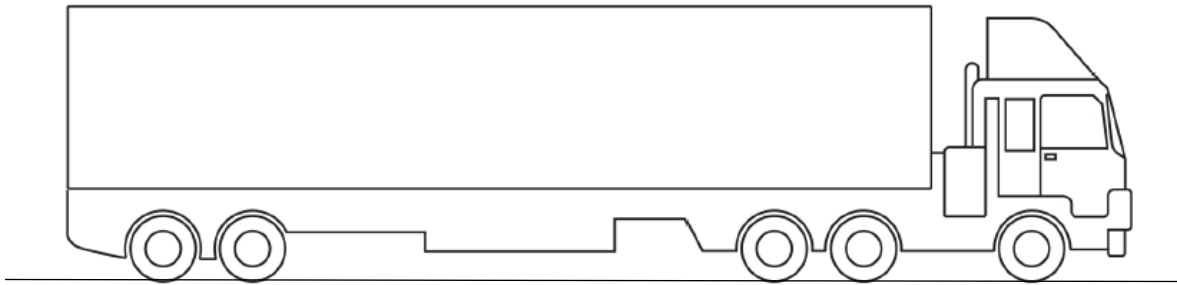


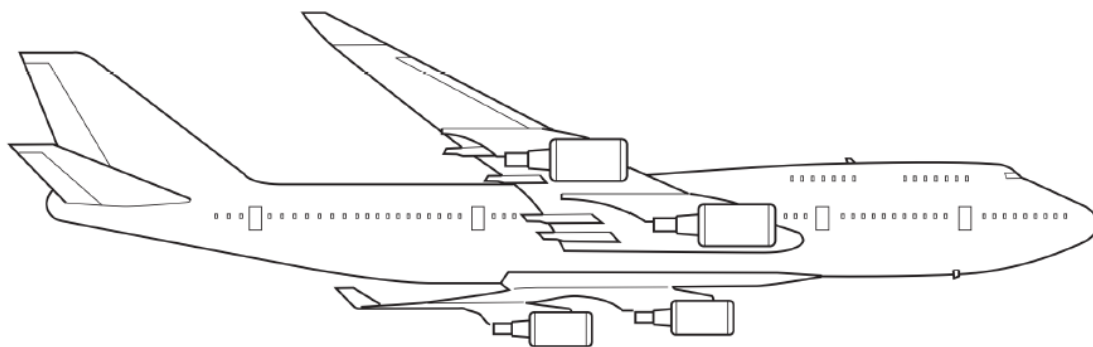
Types of Force

1. Mark with arrows and label the forces acting on the following objects.

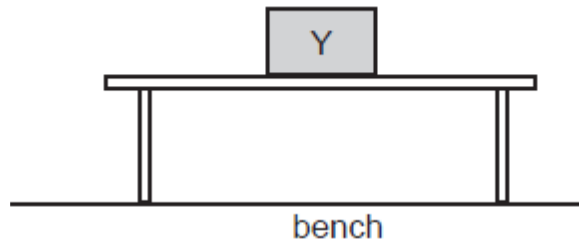
(a) A lorry moving to the right (Mark the forces acting on the lorry)



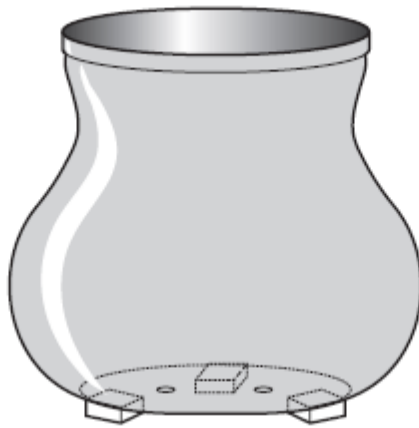
(b) An aircraft flying to the right ((Mark the forces acting on the aircraft)




(c) A box (Y) resting on a bench (Mark the forces acting on the box)




(d) A garden pot resting on three blocks (Mark the forces acting on the garden pot)



(e) A person standing on the floor (Mark the forces acting on the person)



(f) A trolley being pulled by a person (Mark the forces acting on the trolley)



(g) A falling rock (Mark the forces acting on the falling rock)

