Trigonometry-1

Exercise A

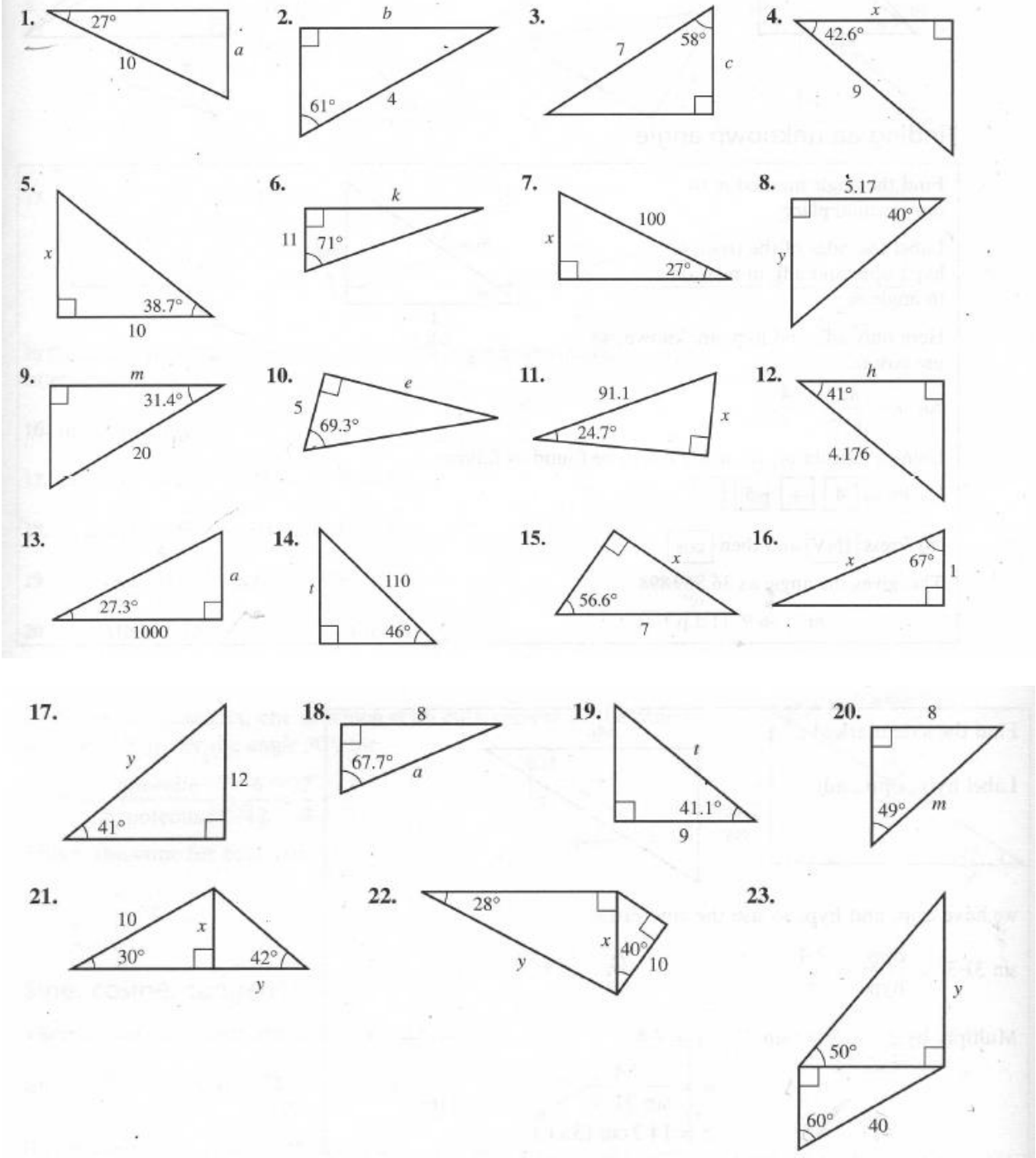

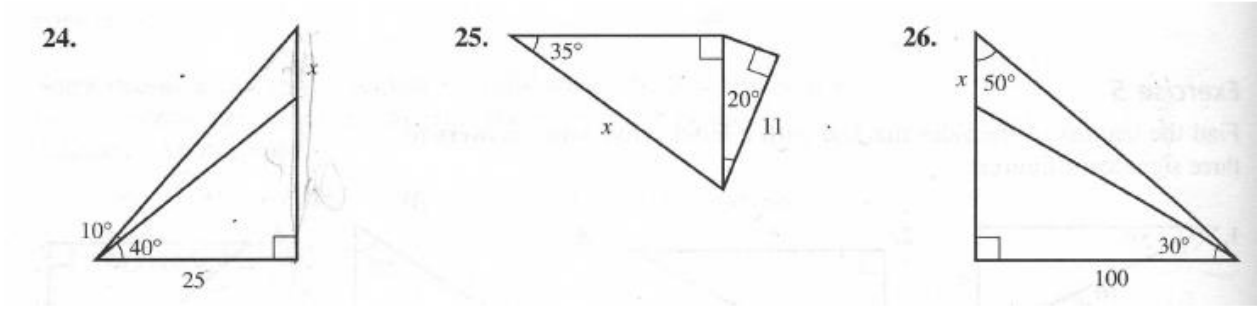

Find the lengths of the sides marked with a letter. Give your answers to three significant figures.

Exercise B

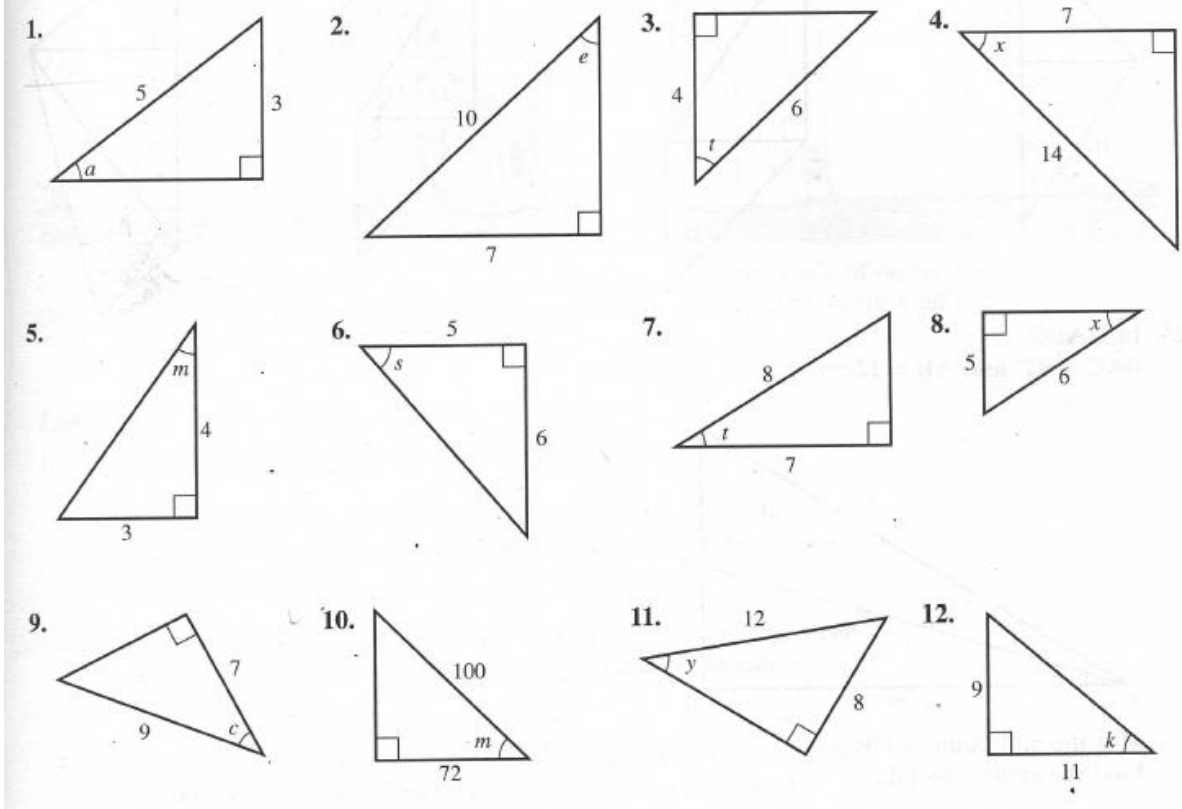

For Questions **1** to **15**, find the angle marked with a letter. All lengths are in cm.

In Questions **16** to **20**, the triangle has a right angle at the middle letter.

16. In $\triangle ABC$, $BC = 4$, $AC = 7$. Find $\widehat{A}$.

17. In $\triangle DEF$, $EF = 5$, $DF = 10$. Find $\widehat{F}$.

18. In $\triangle GHI$, $GH = 9$, $HI = 10$. Find $\widehat{I}$.

19. In $\triangle JKL$, $JL = 5$, $KL = 3$. Find $\widehat{J}$.

20. In $\triangle MNO$, $MN = 4$, $NO = 5$. Find $\widehat{M}$.

In Questions **21** to **24**, find the angle x.

21.

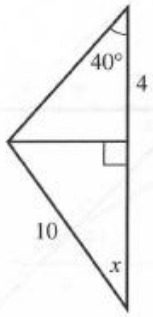

22.

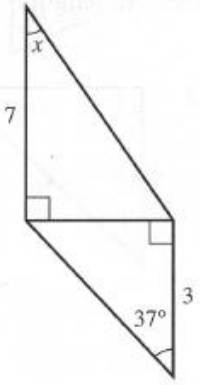

23.

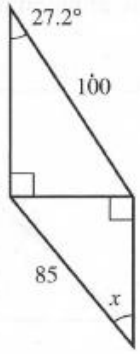

24.

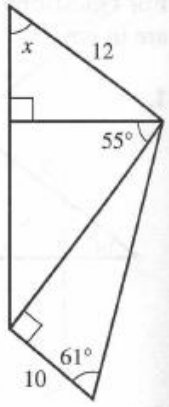

25.

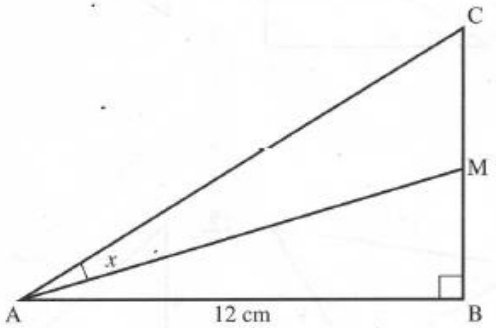

In $\triangle ABC$
$B\widehat{A}C = 42°$ and $AB = 12\,\text{cm}$.

M is the mid-point of CB.
Find the angle x to 1 d.p.